# Double representations

Complete the table below. Part of the first one has been completed for you.

| Build | Represent | Add | Double |
|---|---|---|---|
| 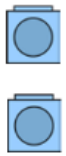 | 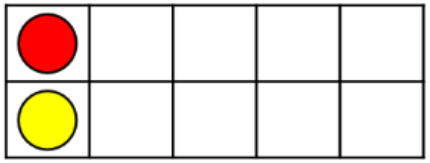 | 1 + 1 = 2 | Double 1 is _____ |
| 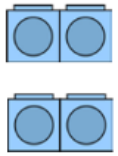 | 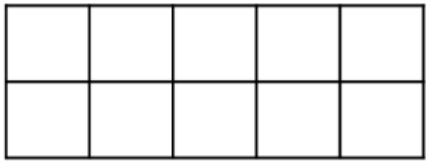 | | Double 2 is _____ |
| 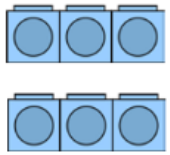 | 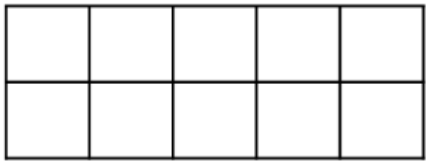 | | Double 3 is _____ |
| 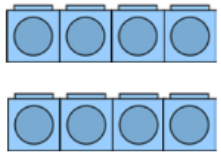 | 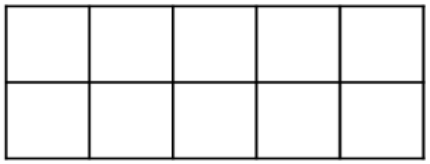 | | Double 4 is _____ |
| 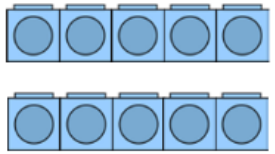 | 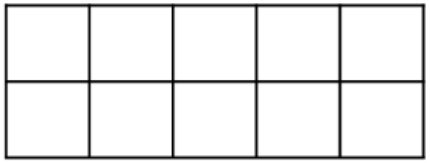 | | Double 5 is _____ |

# Double representations

Complete the table below.

| Build | Represent | Add | Double |
|---|---|---|---|
| 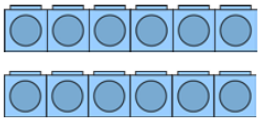 | 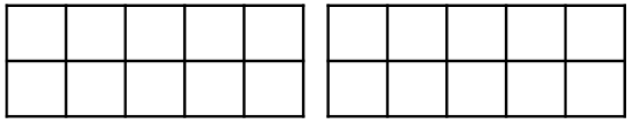 | | Double 6 is _____ |
| 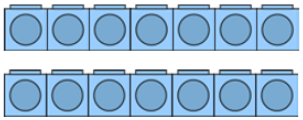 | 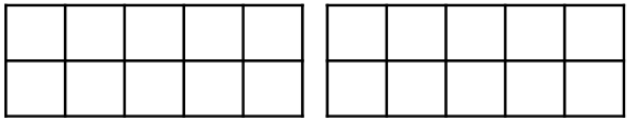 | | Double 7 is _____ |
| 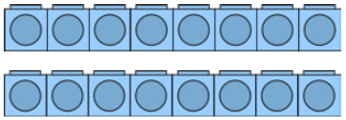 | 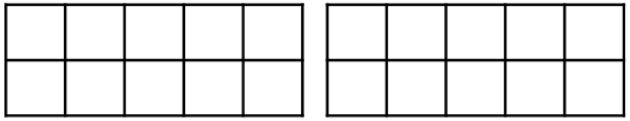 | | Double 8 is _____ |
| 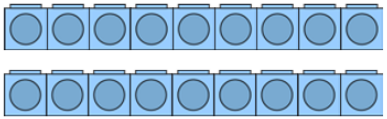 | 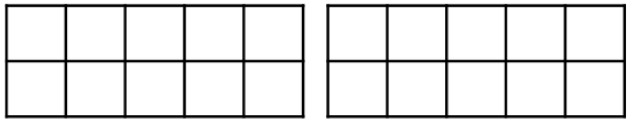 | | Double 9 is _____ |
| 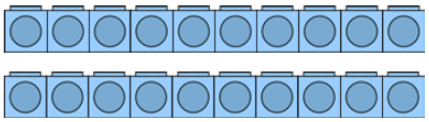 | 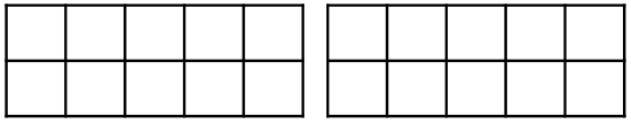 | | Double 10 is _____ |