Measure Length 1

1a.

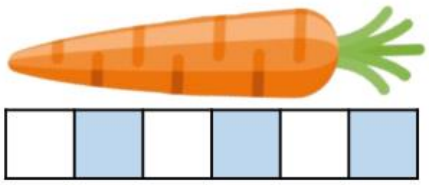

How many cubes long is the carrot?

VF

Measure Length 1

1b.

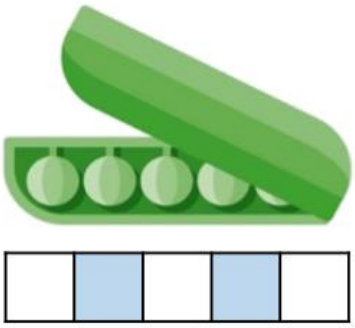

How many cubes long is the pea pod?

VF

2a.

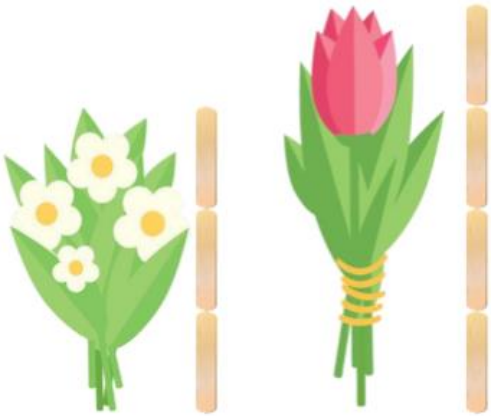

How many lolly sticks does the tallest bunch of flowers measure?

VF

2b.

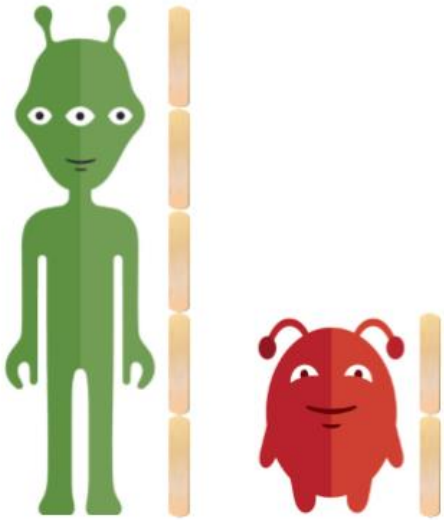

How many lolly sticks does the shortest alien measure?

VF

3a. Tick the insect that is 7 blocks long.

A.

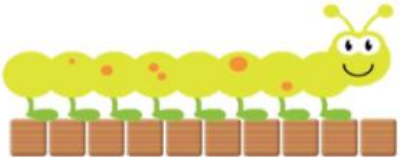

B.

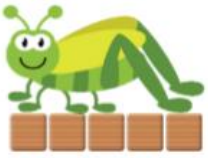

C.

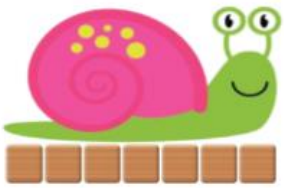

VF

3b.

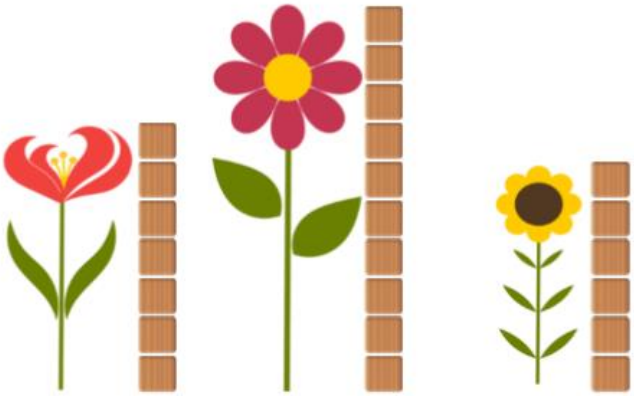

Tick the flower that is 7 blocks tall.

A. B. C.

VF